Year 2 Homework

Recognise a Half

4. Match the statements to the correct images.

1.

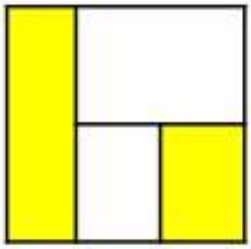

2.

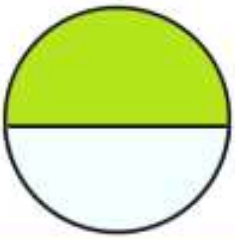

3.

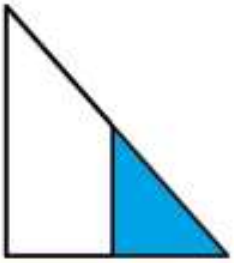

A. The shaded parts are unequal but total a $\frac{1}{2}$.

B. There are two unequal parts.

C. There are 2 equal parts.

VF
HW/Ext

5.

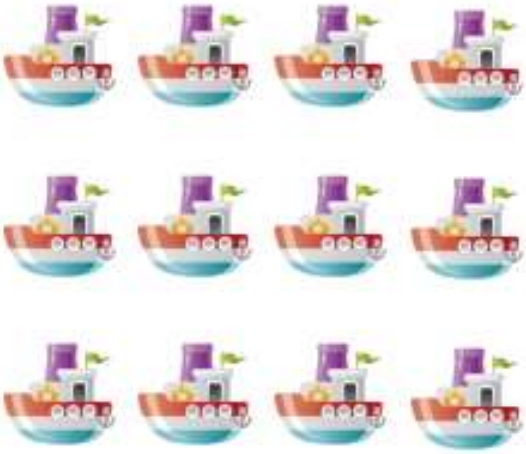

Draw a circle around half of the boats.

VF
HW/Ext

6.

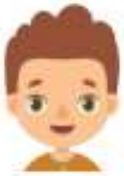

Jack says,

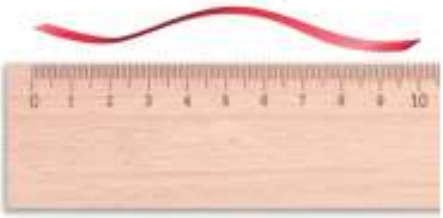

The ribbon is 10cm long. If I want to cut it in half, I will have to cut it along the 5cm mark.

Is Jack correct? Explain how you know.

EPS
HW/Ext

Recognise a Half

7. Match the statements to the correct images.

1.

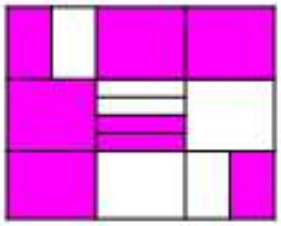

2.

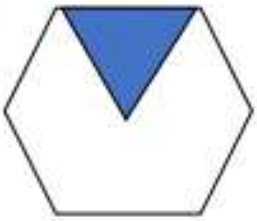

3.

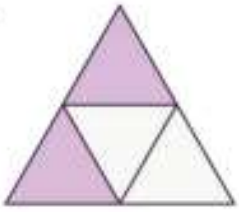

A. The shaded parts equal $\frac{1}{2}$.

B. There are two unequal parts.

C. The shaded parts equal more than $\frac{1}{2}$.

VF
HW/Ext

8.

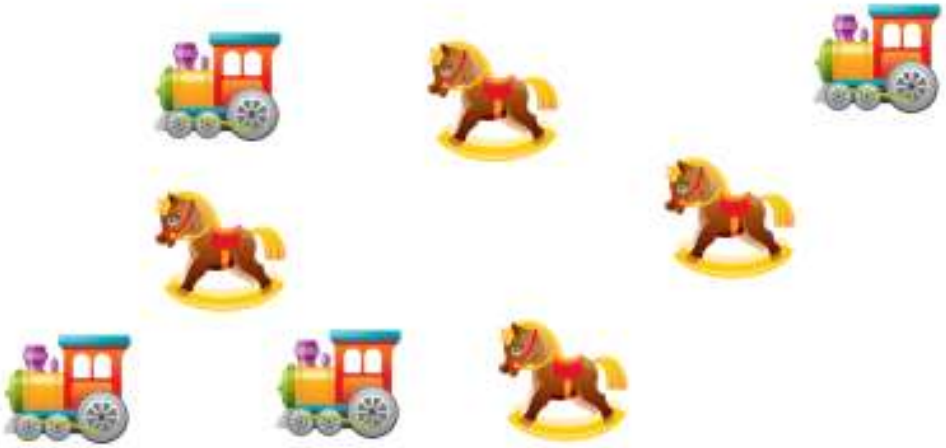

Draw a circle around half of the toys.

VF
HW/Ext

9. Jemma says,

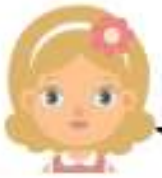

The ribbon is 12cm long. I cut it in half. One of my lengths is now 5cm.

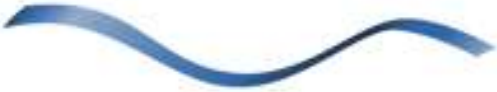

Is Jemma correct? Explain how you know.

RPS
HW/Ext