Equivalent Fractions

These fractions are equivalent. The rectangles are the same. The amount shaded is equivalent.

$\frac{3}{12}$ 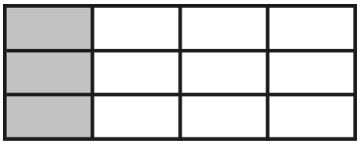 = 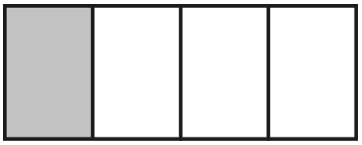 $\frac{1}{4}$

Write the shaded fraction for each rectangle. Cut each section out. Match the rectangles with the equivalent amount shaded and stick each equivalent set together in your book.

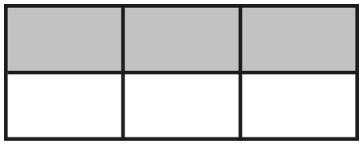

$\frac{\quad}{6}$

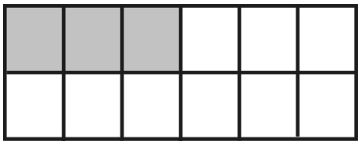

$\frac{\quad}{12}$

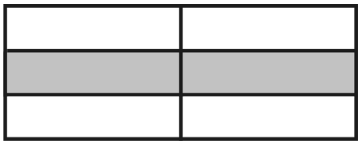

$\frac{\quad}{6}$

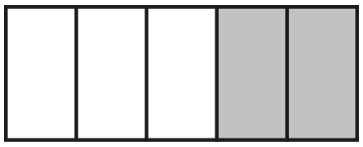

$\frac{\quad}{5}$

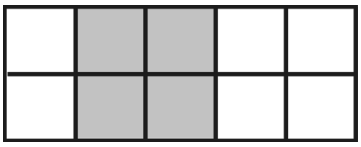

$\frac{\quad}{10}$

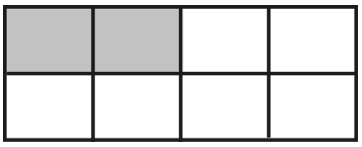

$\frac{\quad}{8}$

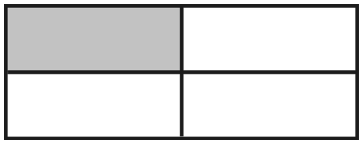

$\frac{\quad}{4}$

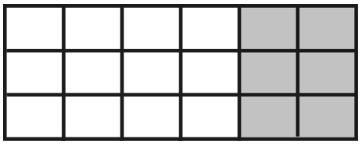

$\frac{\quad}{18}$

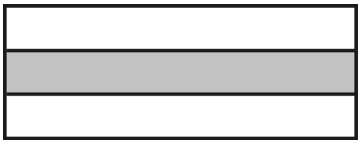

$\frac{\quad}{3}$

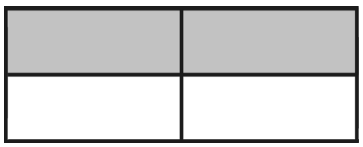

$\frac{\quad}{4}$

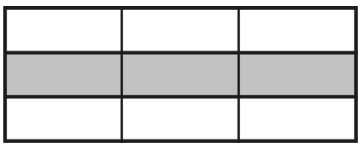

$\frac{\quad}{9}$

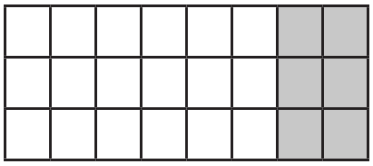

$\frac{\quad}{24}$

visit twinkl.com

Equivalent Fractions

These fractions are equivalent. The rectangles are the same. The amount shaded is equivalent.

$\frac{3}{12}$ 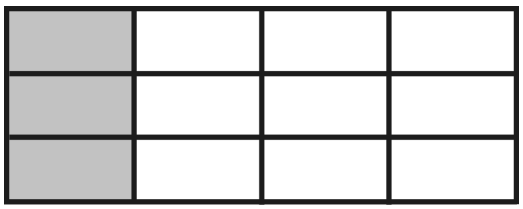 = 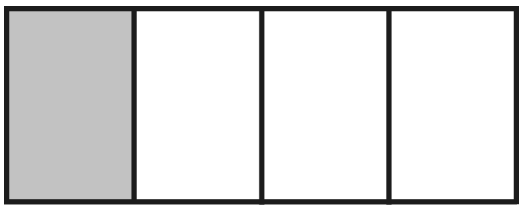 $\frac{1}{4}$

Shade the second shape to be equivalent to the first and write the equivalent fractions.

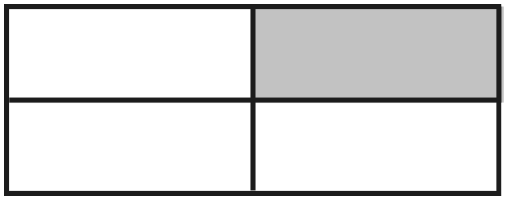 $\frac{1}{4}$ = 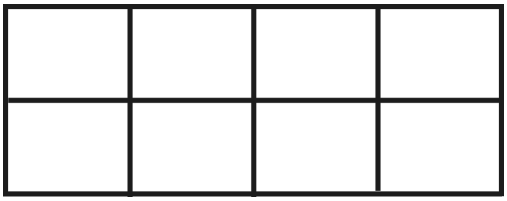 $\frac{\quad}{8}$

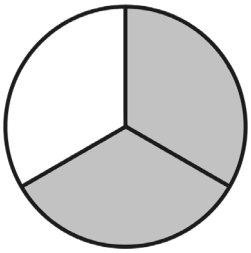 $\frac{\quad}{3}$ = 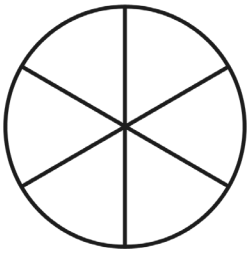 $\frac{\quad}{6}$

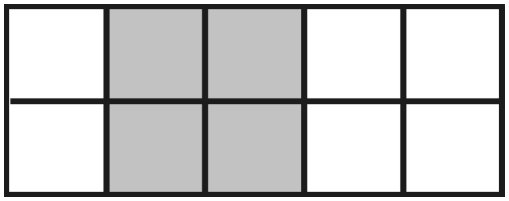 $\frac{\quad}{10}$ = 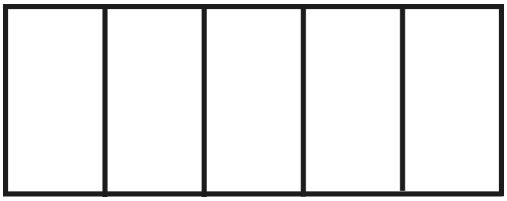 $\frac{\quad}{\quad}$

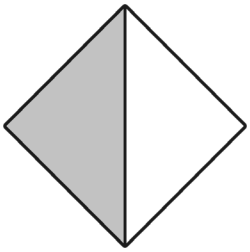 $\frac{\quad}{\quad}$ = 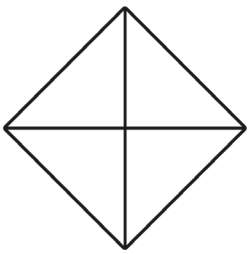 $\frac{\quad}{\quad}$

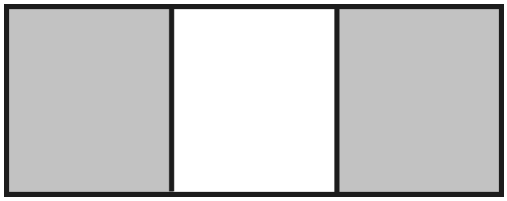 $\frac{\quad}{\quad}$ = 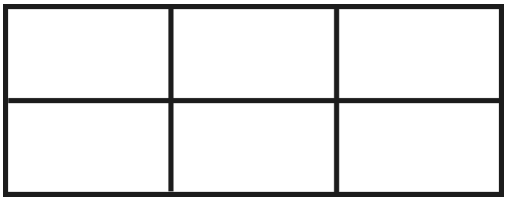 $\frac{\quad}{\quad}$

visit twinkl.com

Equivalent Fractions

These fractions are equivalent. The rectangles are the same. The amount shaded is equivalent.

$\frac{4}{6}$ 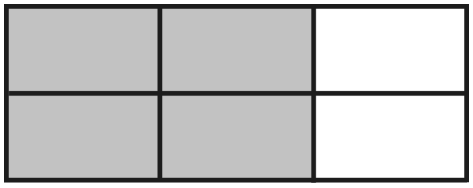 = 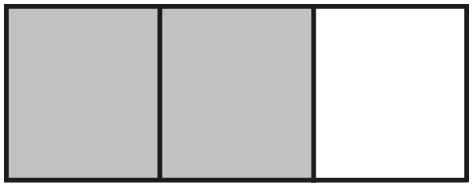 $\frac{2}{3}$

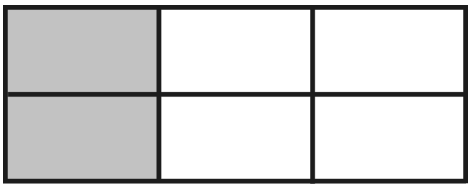

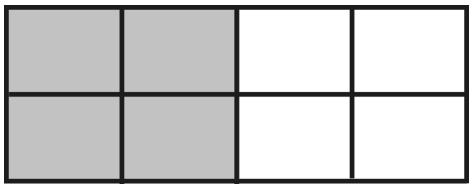

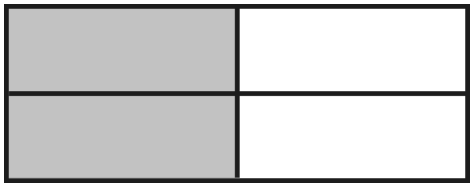

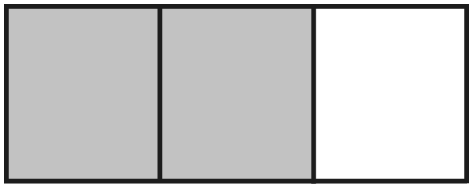

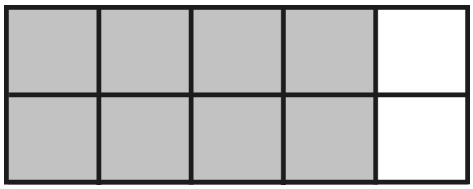

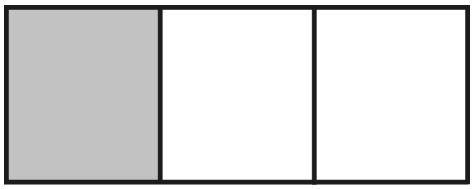

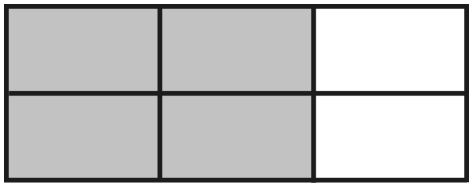

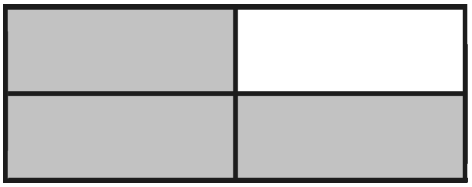

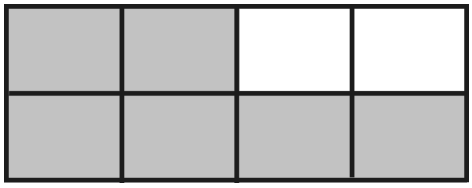

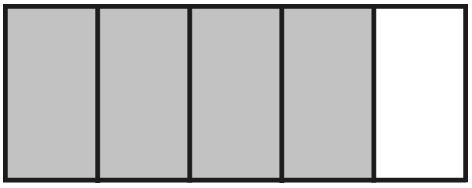

Write the fraction of each shape that is shaded and draw a line to match each equivalent fraction.

visit twinkl.com