Year 2 Maths Homework

Doubling and Halving

Use your doubling and halving knowledge to fill in the missing numbers on the bar models.

1.

5	5

2.

8	
4	

3.

3	3

4.

10	
5	

5.

2	

6.

6	

7.

1	

8.

12	

9.

6	

10.

14	

Halving a Quantity

4.

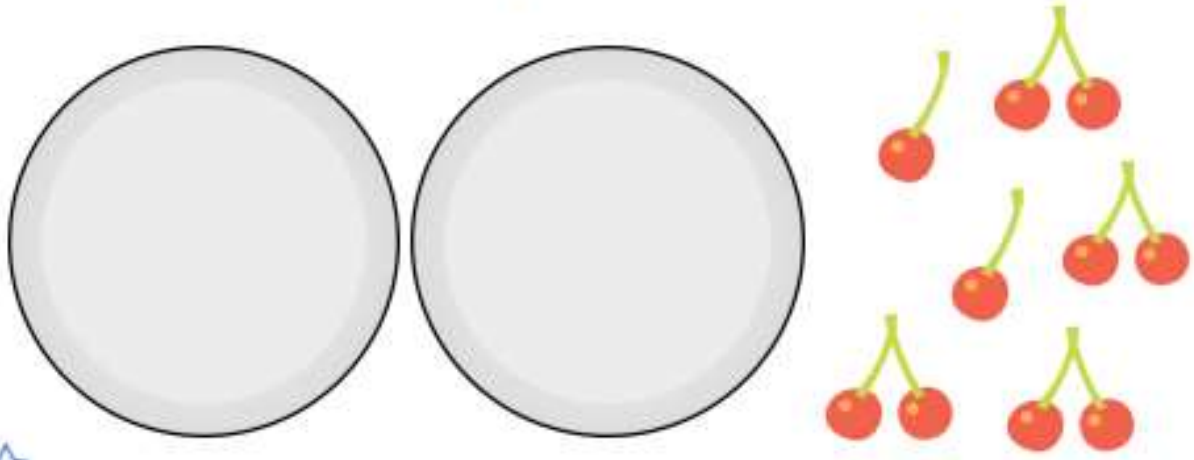

Draw half of the cherries on each plate.

VF
HW/Ext

5.

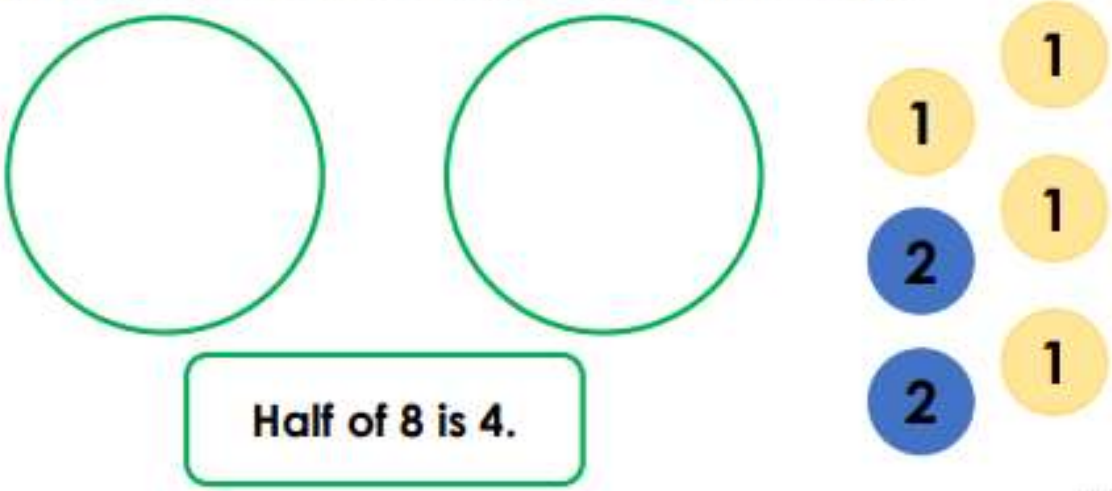

Draw the counters in the correct group to match the statement below.

Half of 8 is 4.

VF
HW/Ext

6.

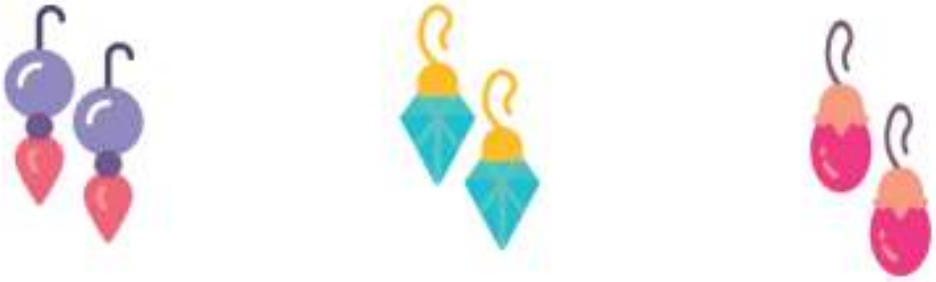

Here are half of Shazia's earrings.

How many earrings does she own? Explain how you know.

BPS
HW/Ext