Y1 Week 1 Maths Homework-

Wednesday 11th September

Reading and Writing Numbers to 20 Worksheet

Can you fill out any missing boxes for each of the numbers below? The first one has been done for you to show you what to do.

Numerals	Number in Words	Tens	Ones	Illustration
20	twenty	2	0	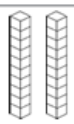
17	seventeen			
9				
	two	0	2	
		1	5	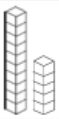
4				
	eleven			
				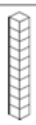
		0	7	

Challenge

Numerals	Number in Words	Hundreds	Tens	Ones	Illustration
					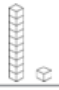

Place value matching - Cut out the numbers and glue them in the correct boxes.

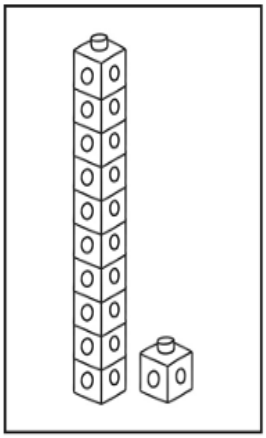

=

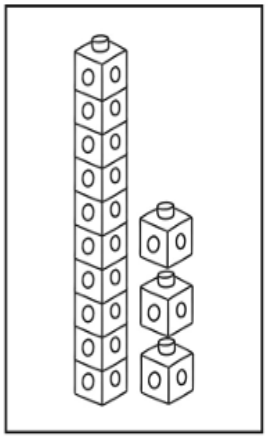

=

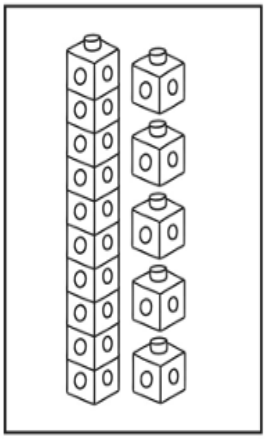

=

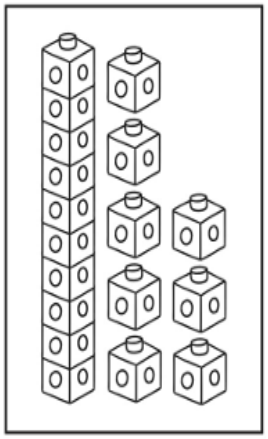

=

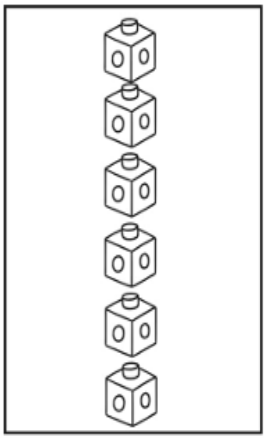

=

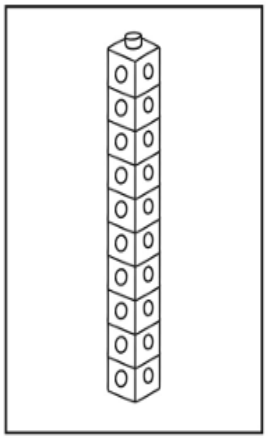

=

11	10	6	13	18	15