Taking Away Ice Creams

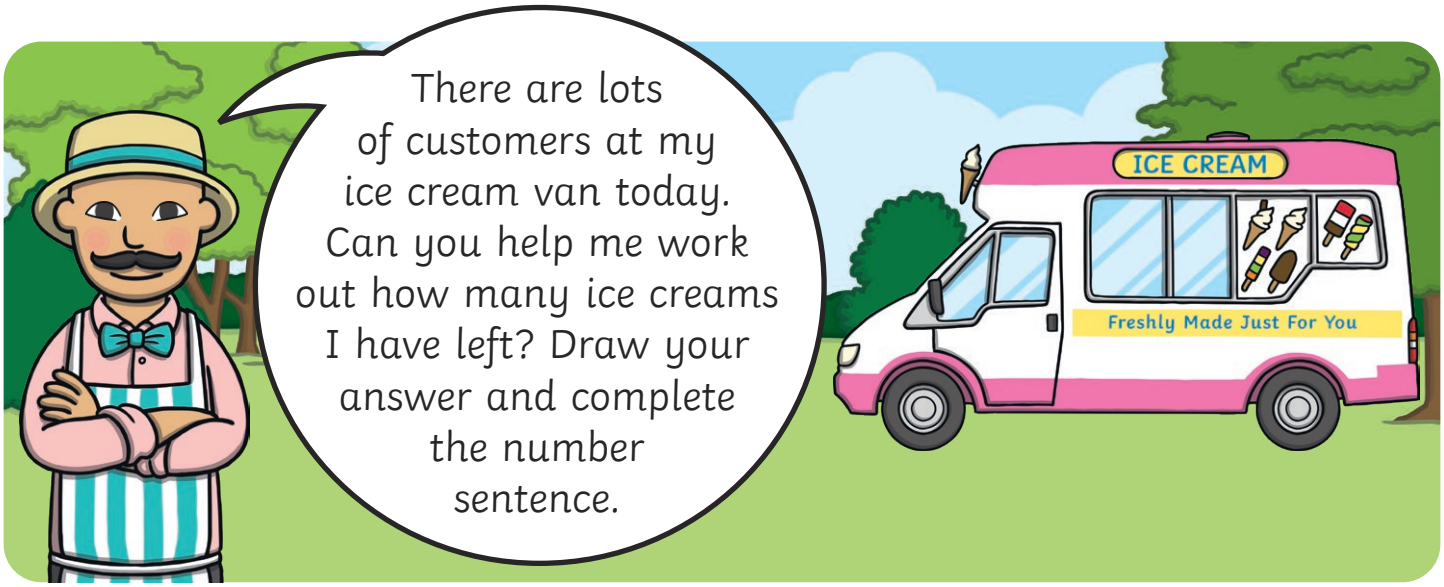

First	Then	Now
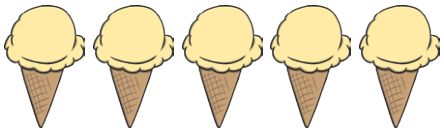	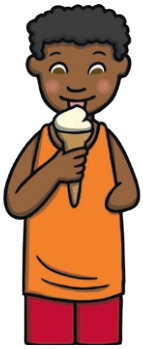	

5 – 1 = ☐

First	Then	Now
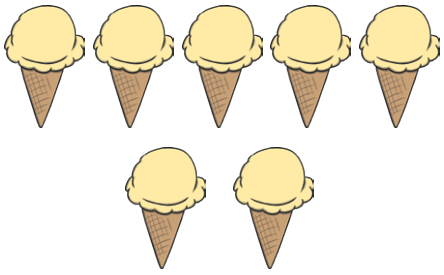	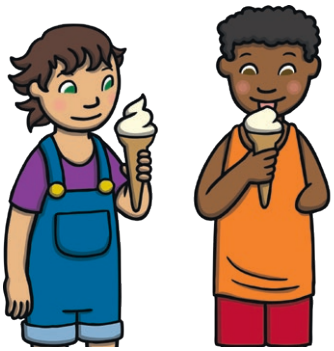	

7 – 2 = ☐

First	Then	Now
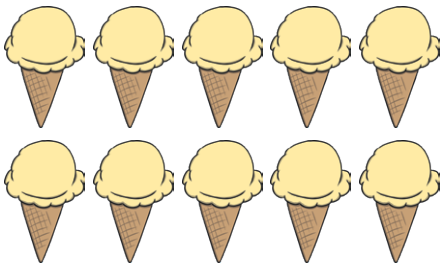	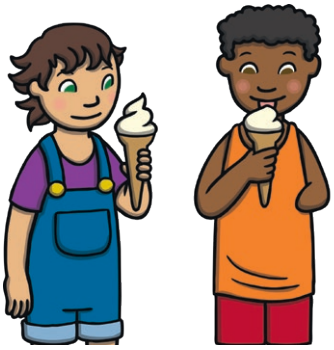	

10 – 2 = ☐

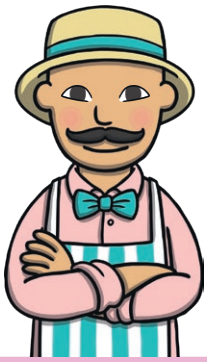

Can you work out how many ice lollies I sold?

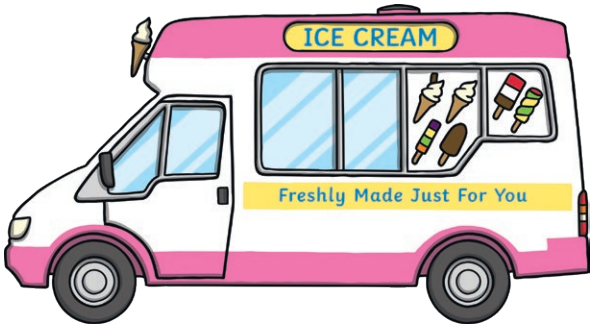

First	Then	Now
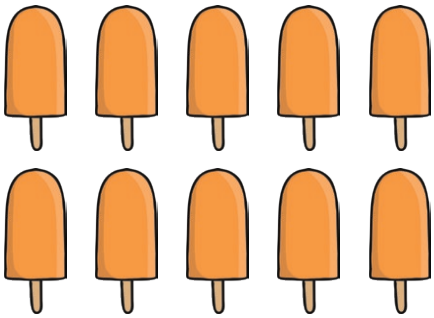		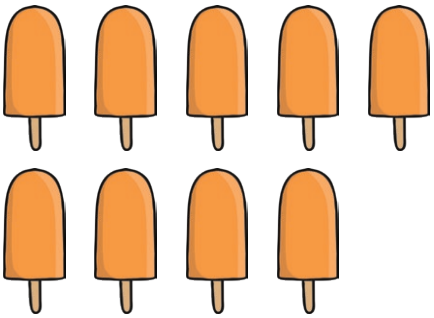

10 – ☐ = 9