









Maths

YEAR 3 AND 4

Draw the analogue clocks
in your homework books
and write the correct time
next to it.

half past six		08.15
quarter past eight		10.15
nine o'clock		06.45
quarter to seven		07.00
quarter past five		09.45
quarter past ten		06.30
quarter to ten		09.00
seven o'clock		05.15