Year 1 – Maths Homework

To help you understand what we have been learning this week I would like you to complete the following questions into your homework book.

I would also like you to spend some time reading with an adult at home and to write this down in the reading record tracking sheet in the front of your homework book.

Remember homework is due in on **WEDNESDAY 5th APRIL.**

Comparing Volume

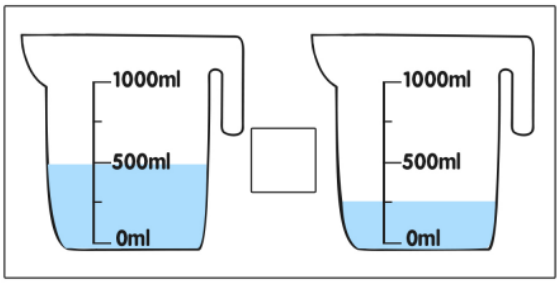

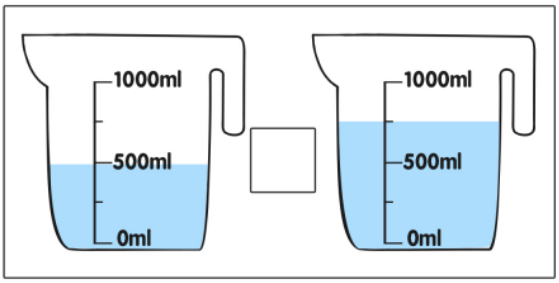

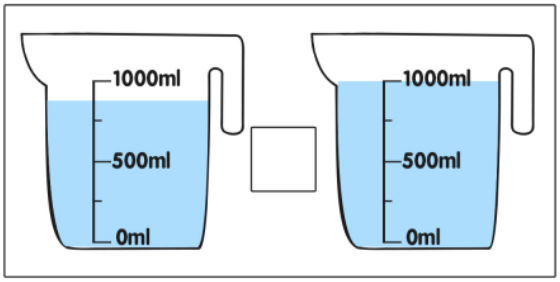

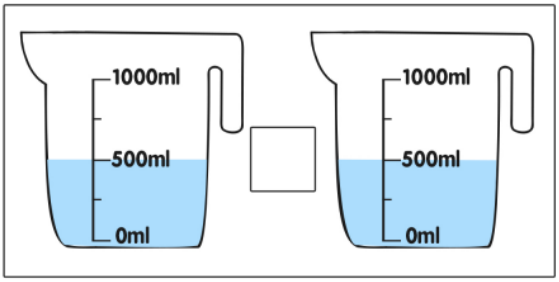

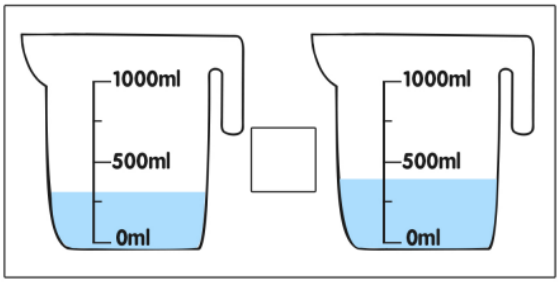

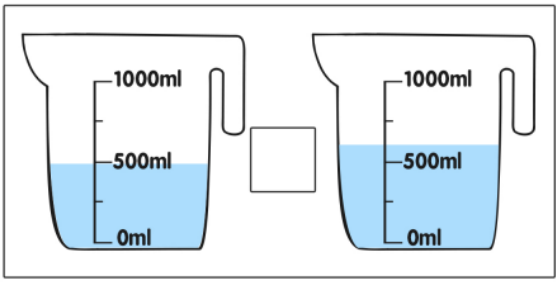

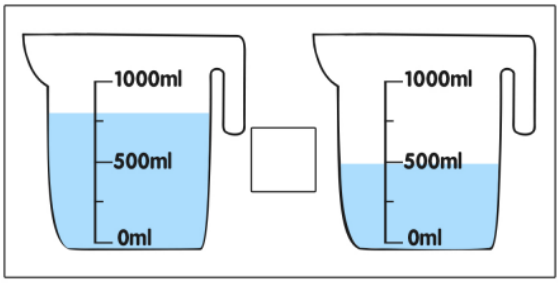

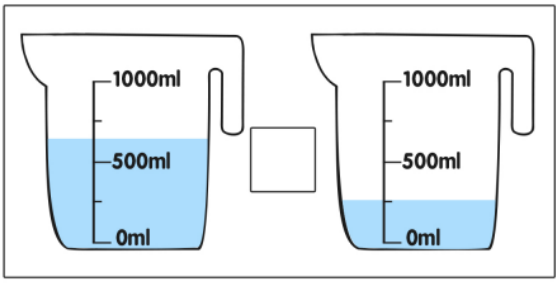

Write the **>**, **<** or **=** symbol to compare the volume.

How Much Does It Hold?

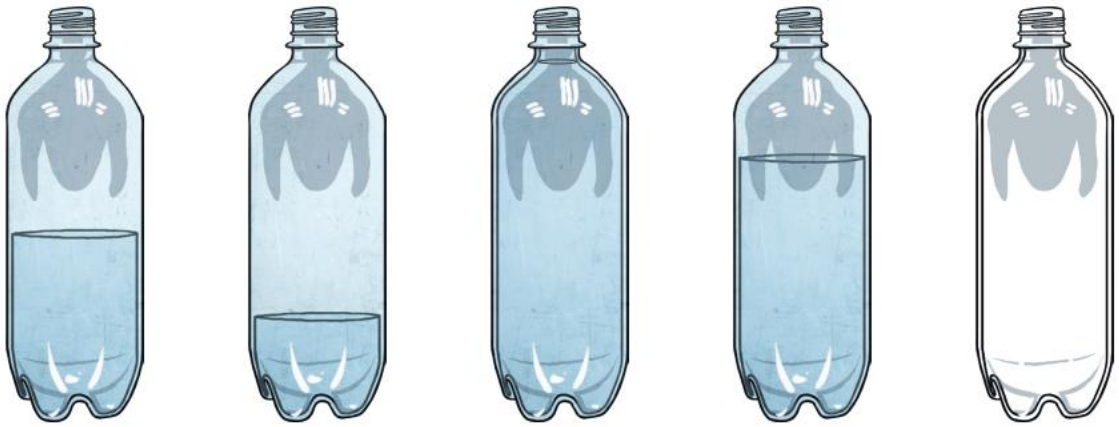

Can you use the words in the box to label the following bottles?

full	nearly full	empty	nearly empty	half full

_____ _____ _____ _____ _____

Which container holds less? Please circle.

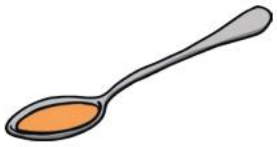

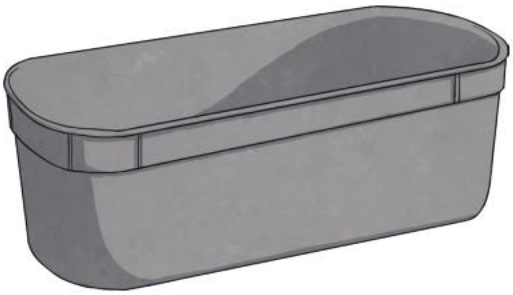

Which container holds more? Please circle.

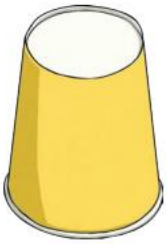

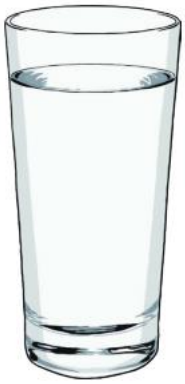