Count squares

1 Count the squares in each shape to find the area.

A

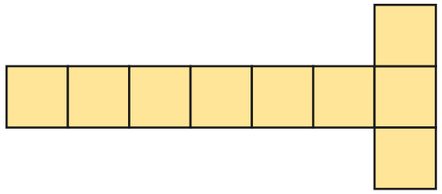

The area is ☐ squares.

B

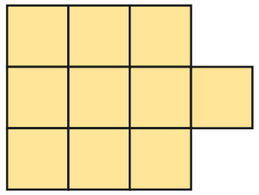

The area is ☐ squares.

C

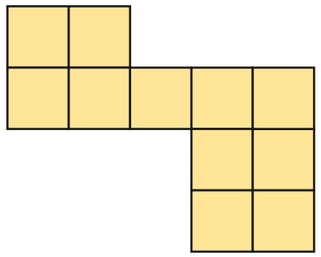

The area is ☐ squares.

Which shape has the greatest area? shape _____

2

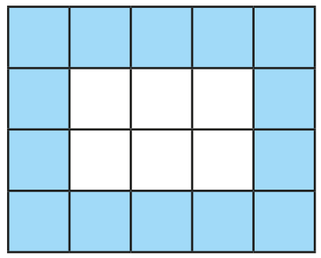

What is the area of the shaded part of the shape?

The area is ☐ squares.

3

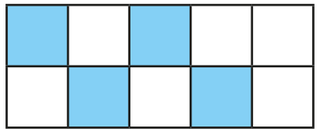

Here is a kitchen tile.

a) What area of the tile is blue? ☐ squares

b) What area of the tile is white? ☐ squares

c) What is the total area of the tile? ☐ squares

4

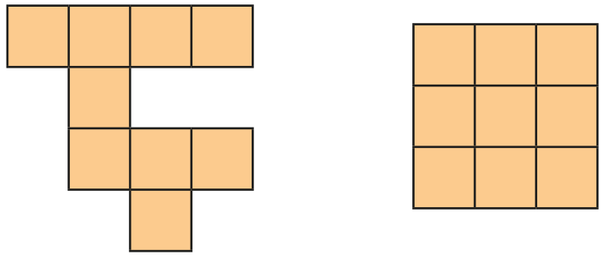

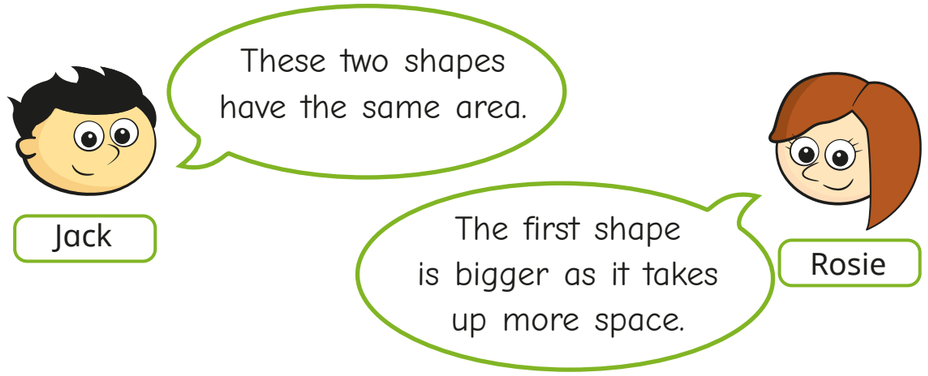

These two shapes are made up of squares of the same size.

Who is correct? _____

Explain how you know.

_____

_____

© White Rose Maths 2022

5

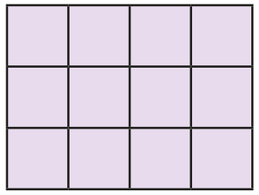

Here is a rectangle.

a) The rectangle has ☐ rows and ☐ columns.

b) What is the area of the rectangle? ☐ squares

c) How did you work out the area?

6

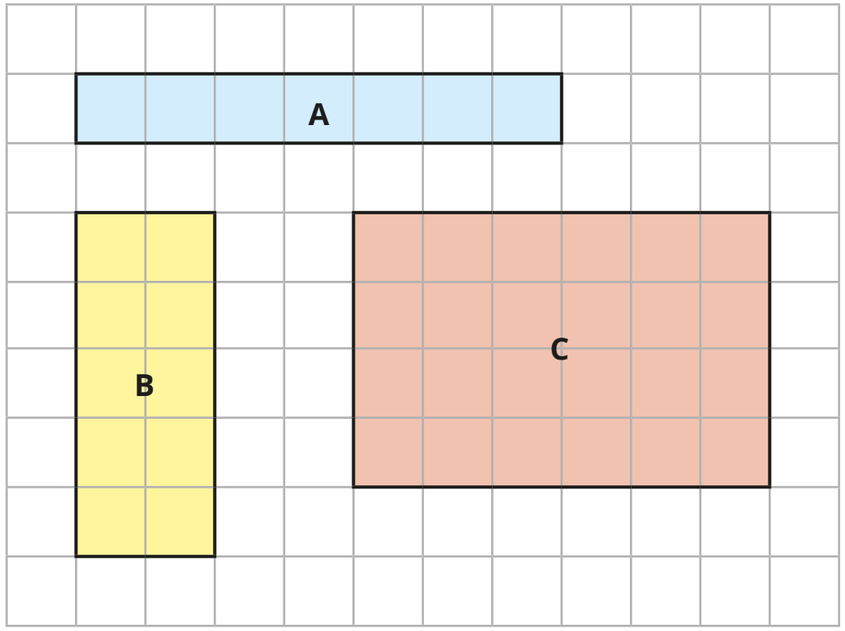

Find the area of each rectangle.

A = ☐ squares **B** = ☐ squares **C** = ☐ squares

7 Nijah and Eva are making shapes.

They each use 6 squares.

Nijah's shape

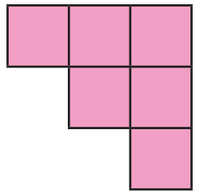

Eva's shape

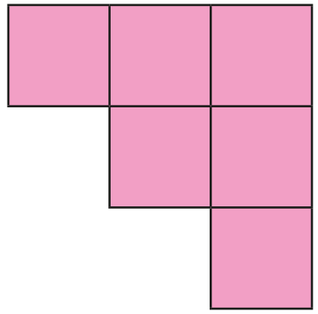

The area of Nijah's shape is equal to the area of Eva's shape.

Is the statement true or false? _____

How do you know?

_____

_____

8 What is the area of each shape?

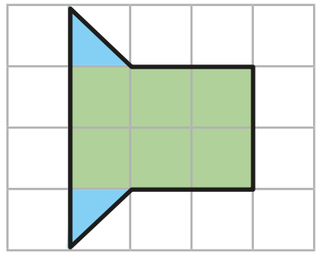

area = ☐ squares

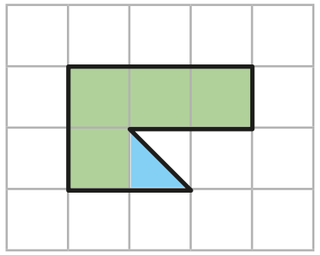

area = ☐ squares

© White Rose Maths 2022