Greater Than or Less Than

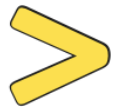

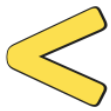

Count the winter-themed objects in each box. Then, draw the correct symbol in the middle box to show which is greater. The first one has been done for you.

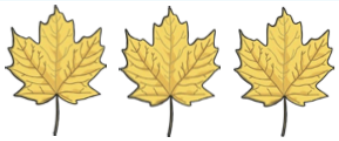 3	<	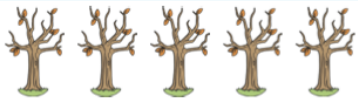 5
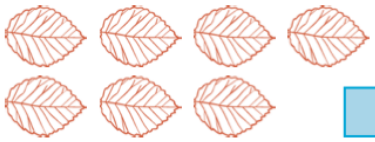		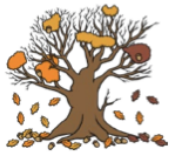
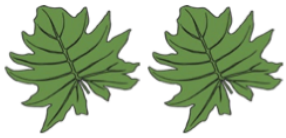		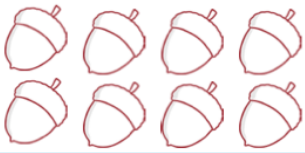
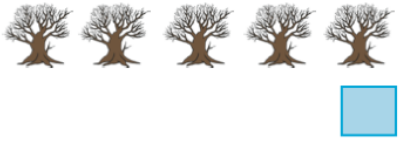		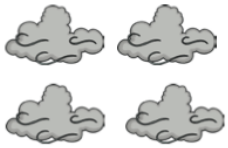
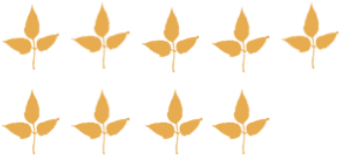		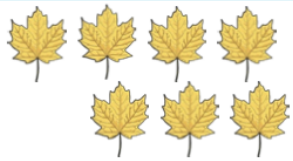
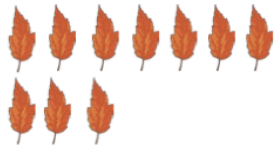		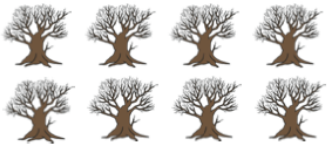
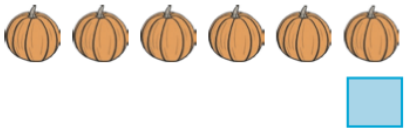		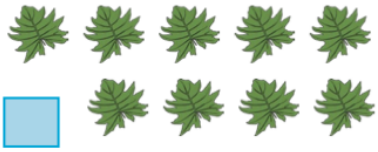
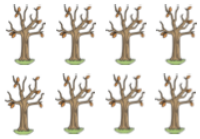		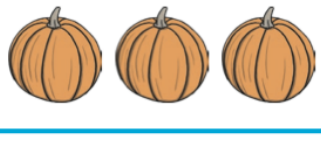

Greater Than or Less Than

Count the autumn objects in each box. Then, draw the correct symbol in the middle box to show which is greater. Remember – the crocodile always wants to eat the bigger number. The first one has been done for you.

>		<
7	<	10

Greater Than or Less Than

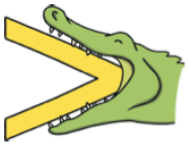

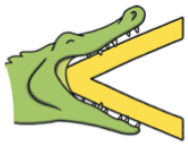

Count the winter-themed objects in each box. Then, draw the correct symbol in the middle box to show which is greater. Remember – the crocodile always wants to eat the bigger number. The first one has been done for you.

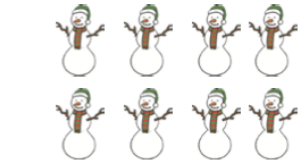 8	<	12 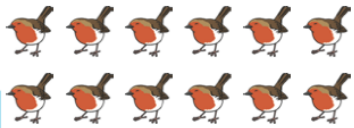
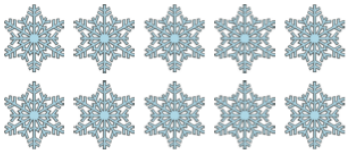		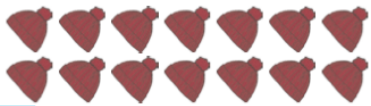
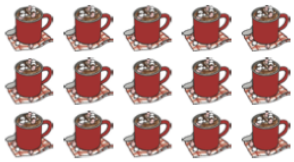		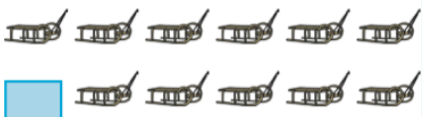
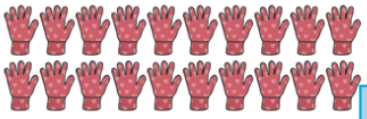		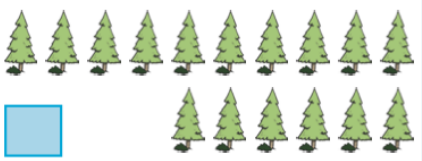
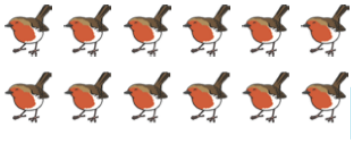		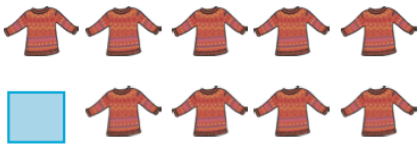
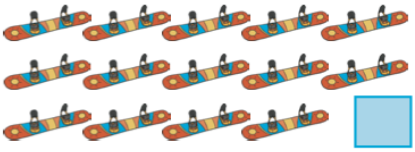		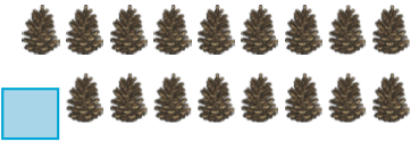
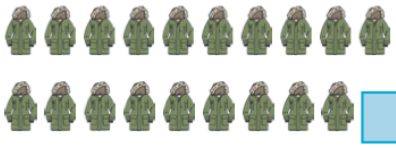		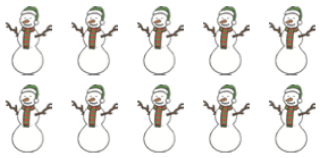
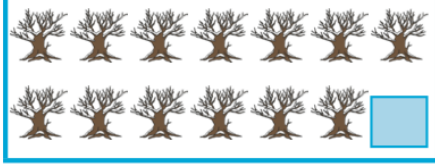		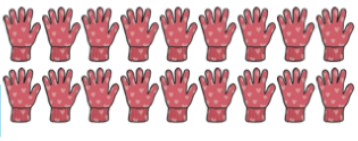