Parallel and Perpendicular

1.

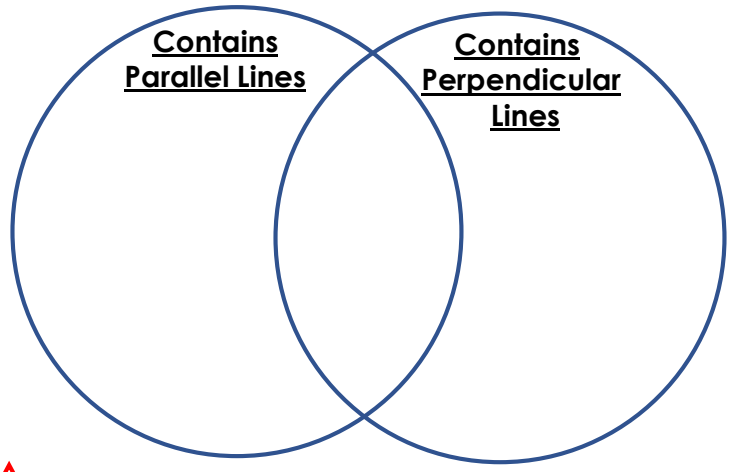

Sort the capital letters into the Venn diagram below.

O L H

F G

S

D

VF
HW/Ext

2.

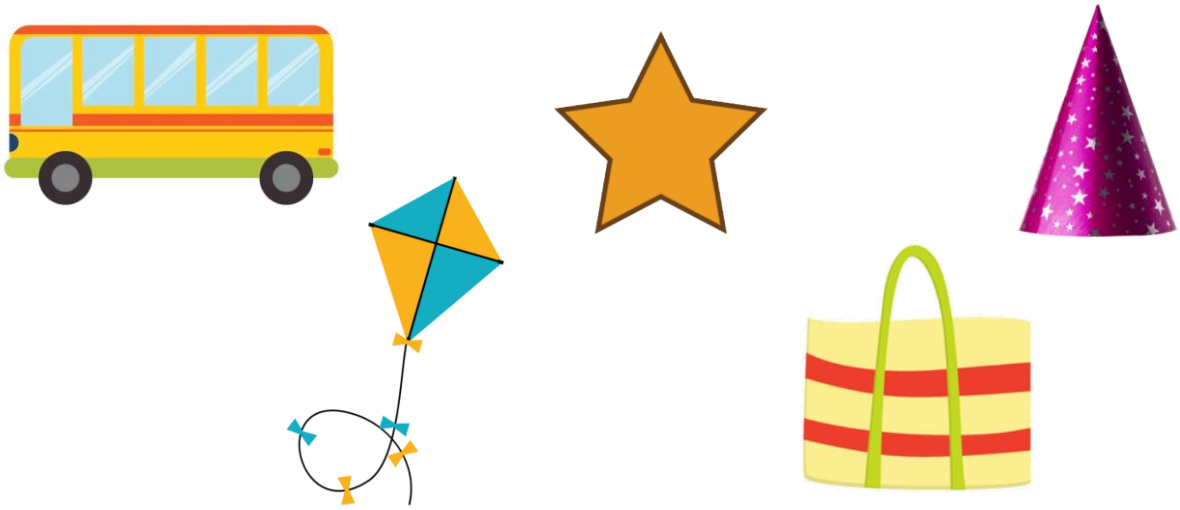

Circle the objects which contain perpendicular lines.

D

VF
HW/Ext

3. Zak is drawing lines.

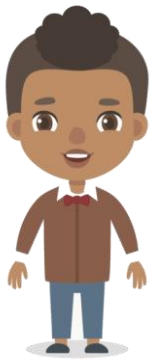

All of the lines that I have drawn are parallel.

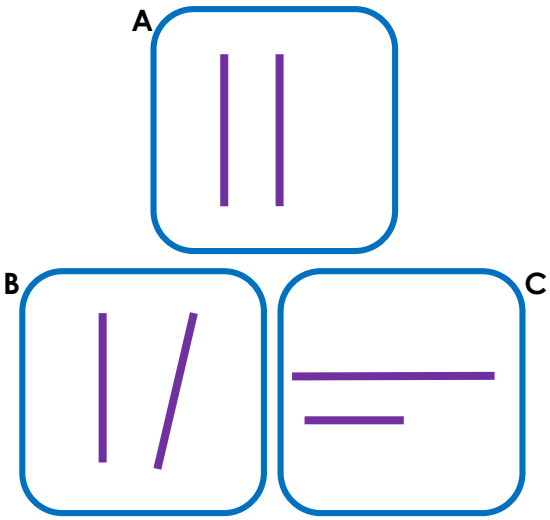

Is Zak correct? Explain your answer.

D

RPS
HW/Ext

© Classroom Secrets Limited 2019

Parallel and Perpendicular

4.

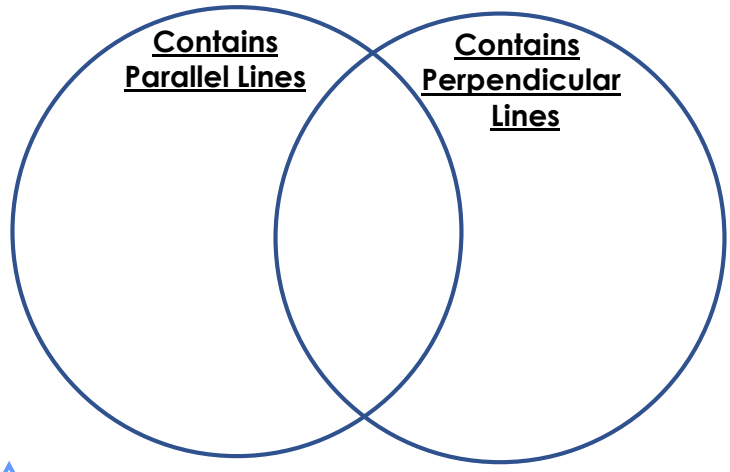

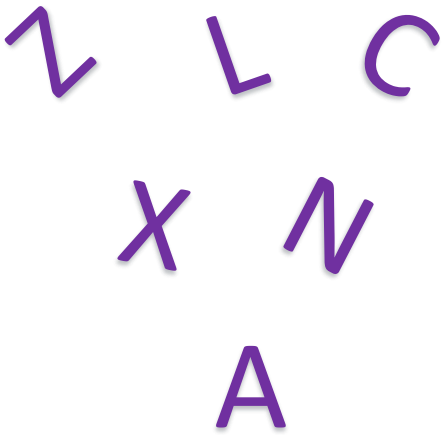

Sort the capital letters into the Venn diagram below.

E

VF
HW/Ext

5.

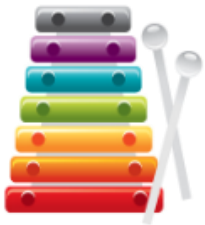

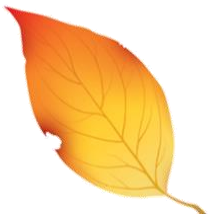

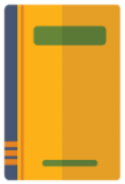

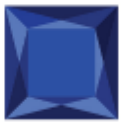

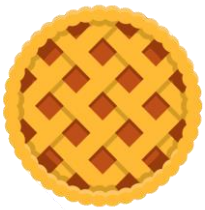

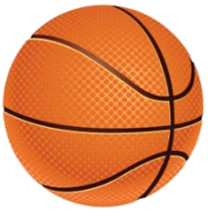

Circle the objects which contain parallel lines.

E

VF
HW/Ext

6. Thomas is drawing lines.

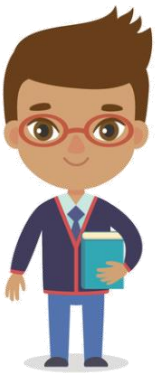

All of the lines that I have drawn are perpendicular.

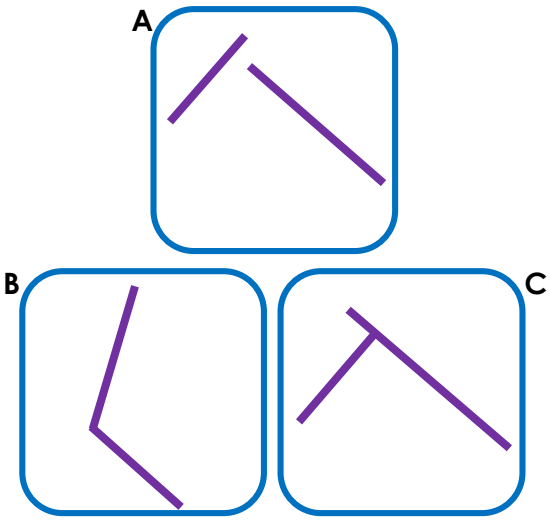

Is Thomas correct? Explain your answer.

E

RPS
HW/Ext

© Classroom Secrets Limited 2019