







Maths Homework - EYFS


Please draw and write in your **red homework books**.

First	Then	Now
 A pond with two ducks swimming in the water. The pond is surrounded by rocks and green grass.	 A pond with two ducks swimming in the water. A large white circle with a black question mark is overlaid on the pond. The pond is surrounded by rocks and green grass.	 A pond with four ducks swimming in the water. The pond is surrounded by rocks and green grass.




$$\boxed{2} + \boxed{} = \boxed{4}$$

First	Then	Now
		




$$\boxed{3} + \boxed{} = \boxed{4}$$






$$\boxed{5} + \boxed{} = \boxed{10}$$

First	Then	Now
		

5 + 3 =

First	Then	Now
		

$$\boxed{5} + \boxed{5} = \boxed{}$$

First	Then	Now
		

$$\boxed{} + \boxed{3} = \boxed{7}$$