Homework/Extension
Step 5: AM and PM

National Curriculum Objectives:

Mathematics Year 3: (3M4d) Estimate and read time with increasing accuracy to the nearest minute; record and compare time in terms of seconds, minutes and hours; use vocabulary such as o'clock, a.m./p.m., morning, afternoon, noon and midnight

Differentiation:

Questions 1, 4 and 7 (Varied Fluency)
Developing Match the analogue and digital clocks to the corresponding times. Includes 10 minute intervals.
Expected Match the analogue and digital clocks to the corresponding times. Includes 5 minute intervals.
Greater Depth Match the analogue and digital clocks to the corresponding times. Includes 1 minute intervals.

Questions 2, 5 and 8 (Varied Fluency)
Developing Put the times in order to complete the timetable when telling the time using digital times. Includes 10 minute intervals.
Expected Put the times in order to complete the timetable when telling the time using digital times. Includes 5 minute intervals.
Greater Depth Put the times in order to complete the timetable when telling the time using digital times. Includes 1 minute intervals.

Questions 3, 6 and 9 (Reasoning and Problem Solving)
Developing Decide which statement is correct when telling the time using analogue and digital clocks. Includes 10 minute intervals.
Expected Decide which statement is correct when telling the time using analogue and digital clocks. Includes 5 minute intervals.
Greater Depth Decide which statement is correct when telling the time using analogue and digital clocks. Includes 1 minute intervals.

More Year 3 Time resources.

Did you like this resource? Don't forget to review it on our website.

© Classroom Secrets Limited 2019

AM and PM

1. Match the times to the correct analogue or digital clock time.

A. Ten minutes past nine in the morning	B. Half past eight at night	C. Twenty minutes past five in the evening	D. Ten minutes to eleven at night

1. 8:30pm

2. 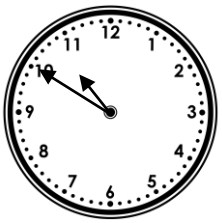

3. 9:10am

4. 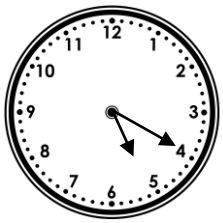

D

VF
HW/Ext

2. Ben is filling in his timetable. Order the times by putting them in the correct place on the timetable.

8:30am	12:10pm	9:10am	2:40pm	3:30pm

	Breakfast	Maths	Lunch	Afternoon assembly	Home time
Monday					

D

VF
HW/Ext

3. Hafsa and Chuan are going on boat ride. They need to be at the dock thirty minutes before their boat leaves.

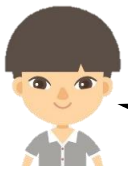

Chuan: We will need to arrive at 11:30am.

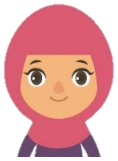

Hafsa: We will need to arrive at 11:30pm.

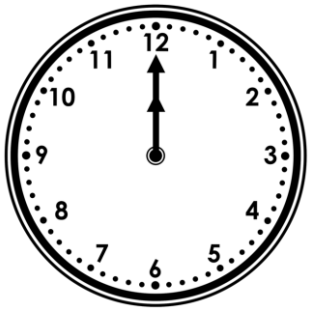

The boat leaves at:

midday

Who has the correct time? Explain how you know.

D

RPS
HW/Ext

© Classroom Secrets Limited 2019

AM and PM

4. Match the times to the correct analogue or digital clock time.

A. Five minutes to nine in the morning	B. Five minutes past eleven at night	C. Ten minutes past seven in the evening	D. Five minutes past eight in the morning

1. 8:05am

2. 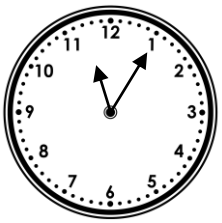

3. 8:55am

4. 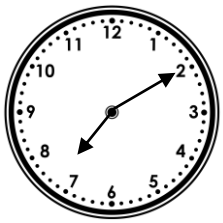

E

VF
HW/Ext

5. Ellie is filling in her timetable. Order the times by putting them in the correct place on the timetable.

10:30am	2:30pm	10:55am	9:05am	12:25pm	1:15pm

	Maths	Break	English	Lunch	Science	Art
Morning						
Afternoon						

E

VF
HW/Ext

6. Steph and Sean are going on holiday. They need to be at the airport two hours before their flight.

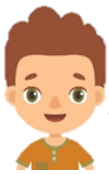

Sean: We will need to arrive at 12:10pm.

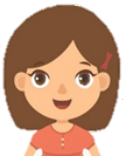

Steph: We will need to arrive at 12:10am.

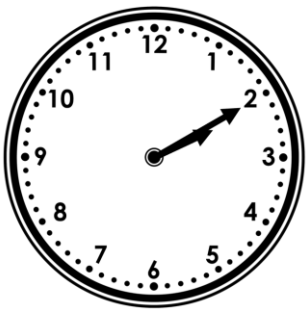

The early morning flight leaves at:

Who has the correct time? Explain how you know.

E

RPS
HW/Ext

© Classroom Secrets Limited 2019

AM and PM

7. Match the times to the correct analogue or digital clock time.

A. 6 minutes past 8 in the morning	B. 6 minutes to eight in the evening	C. 8 minutes past 6 in the evening	D. 8 minutes to 6 in the morning

1. 6:08pm

2. 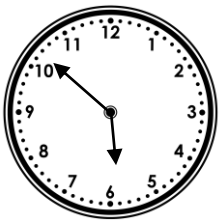

3. 8:06am

4. 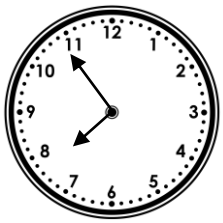

GD

VF
HW/Ext

8. Josh is filling in the TV timetable. Order the times by putting them in the correct place on the timetable.

10:24am	10:45 at night	Midday	7:36pm	6:13 in the morning	2:15pm

	Breakfast News	Morning Chat show	Home Reno	Cook with Me	Bedtime Stories	Nightly News
Morning						
Afternoon						

GD

VF
HW/Ext

9. Alice and Gabriel are going on a trip. They need to be at the train station to collect their tickets twenty-seven minutes before the train departs.

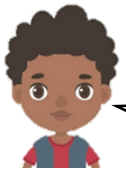

Gabriel: We will need to arrive at 12:06pm.

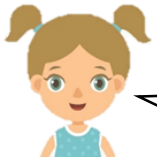

Alice: We will need to arrive at 11:12am.

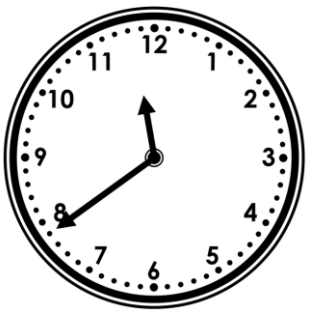

The late morning train leaves at:

Who has the correct time? Explain how you know.

GD

RPS
HW/Ext

© Classroom Secrets Limited 2019

Homework/Extension
AM and PM

Developing

1. A matches clock 3; B matches clock 1; C matches clock 4; D matches clock 2

2.

	Breakfast	Maths	Lunch	Afternoon assembly	Home time
Monday	8:30am	9:10am	12:10pm	2:40pm	3:30pm

3. Chuan is correct. Thirty minutes earlier would be in the morning so it would be 11:30am. Hafsa's time shows 11 and a half hours later.

Expected

4. A matches clock 3; B matches clock 2; C matches clock 4; D matches clock 1

5.

	Maths	Break	English	Lunch	Science	Art
Morning	9:05am	10:30am	10:55am			
Afternoon				12:25pm	1:15pm	2:30pm

6. Steph is correct. Two hours earlier would be 12:10am. Sean's time shows 10 hours later.

Greater Depth

7. A matches clock 3; B matches clock 4; C matches clock 1; D matches clock 2

8.

	Breakfast News	Morning Chat show	Home Reno	Cook with Me	Bedtime Stories	Nightly News
Morning	6:13 in the morning	10:24am				
Afternoon			Midday	2:15pm	7:36pm	10:45 at night

9. Alice is correct. Twenty-seven minutes earlier would be 11:12am. Gabriel's time shows twenty-seven minutes later.

© Classroom Secrets Limited 2019