Progress check

Year 4

Mathematics

Paper 2: reasoning and problem solving

First name						
Middle name						
Last name						
Date of birth	Day		Month		Year	
Teacher						

These assessments have been designed by White Rose Maths.
For more information, please visit **www.whiterosemaths.com**

White Rose Maths

[BLANK PAGE]

Please do not write on this page.

Instructions

You **may not** use a calculator to answer any questions in this test.

Questions and answers

You have **35 minutes** to complete this test.

Follow the instructions for each question.

Work as quickly and as carefully as you can.

If you need to do working out, you can use the space around the question.

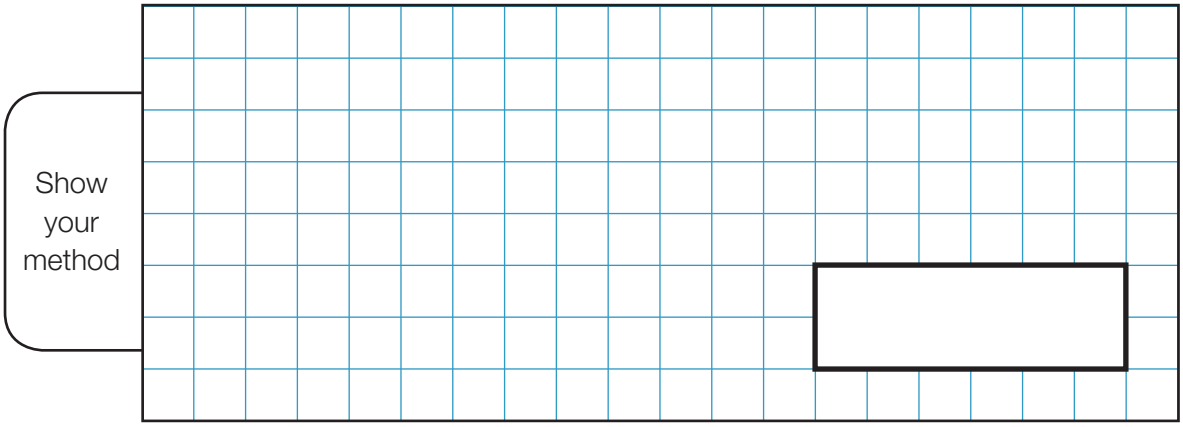

Some questions have a method box like this:

For these questions you may get a mark for showing your method.

If you cannot do one of the questions, **go on to the next one**.

You can come back to it later, if you have time.

If you finish before the end, **go back and check your work**.

Marks

The number under each line at the side of the page tells you the maximum number of marks for each question.

1 There are 380 cars in a car park.

120 cars leave.

How many cars are now in the car park?

cars

1 mark

2 Tick the statements that are true.

$3 \times 4 = 4 + 4 + 4$ ☐

$3 \times 4 = 4 \times 3$ ☐

$3 \times 4 = 2 \times 6$ ☐

$3 \times 4 = 12 \times 2$ ☐

1 mark

3

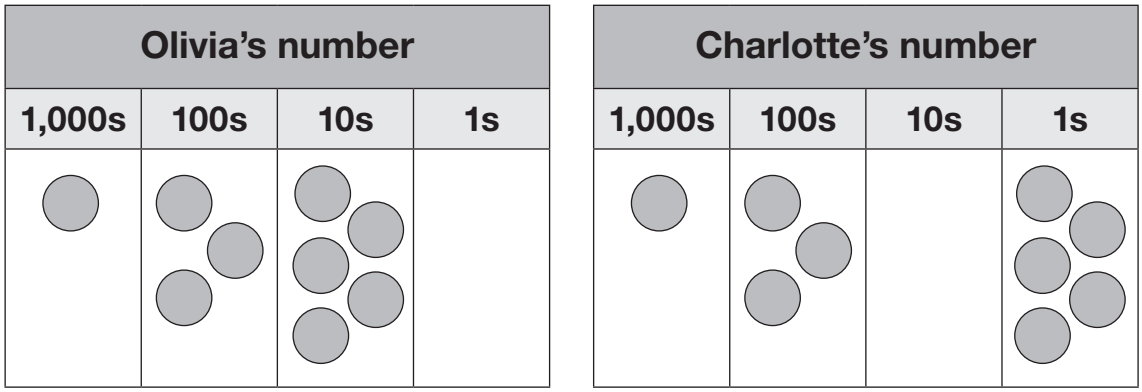

Olivia and Charlotte are representing numbers on a grid.

Who has represented 1,305?

Circle

Olivia **Charlotte** **Both of them**

1 mark

4

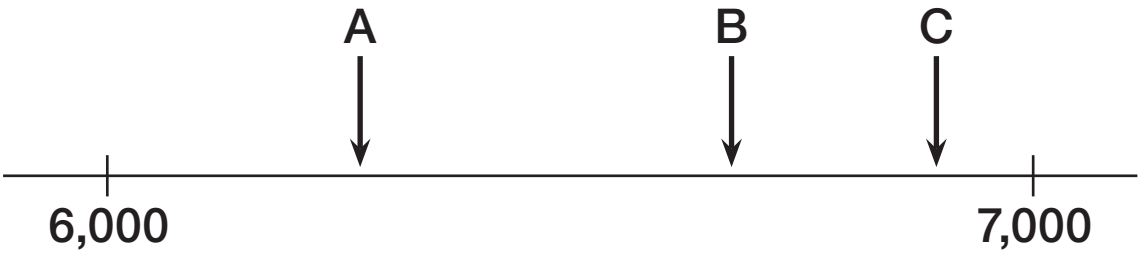

The letters A, B and C represent three numbers.

Write the correct letter next to each number.

6,726 ☐

6,920 ☐

6,355 ☐

1 mark

Round 6,355 to the nearest thousand.

☐

1 mark

5

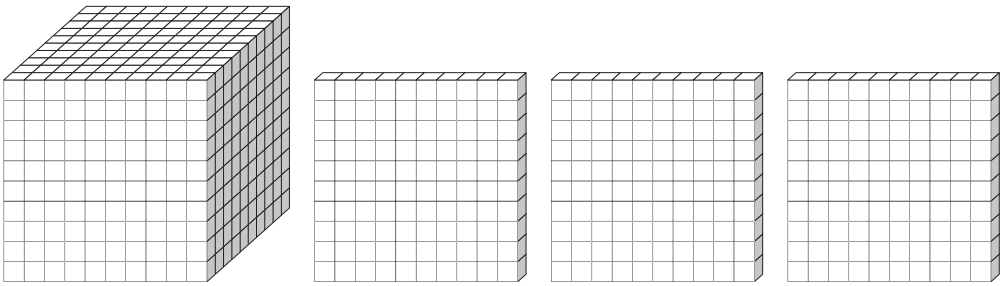

Kallan makes a number.

Write Kallan's number in words.

_____

1 mark

Kallan wants to partition his number in **different** ways.

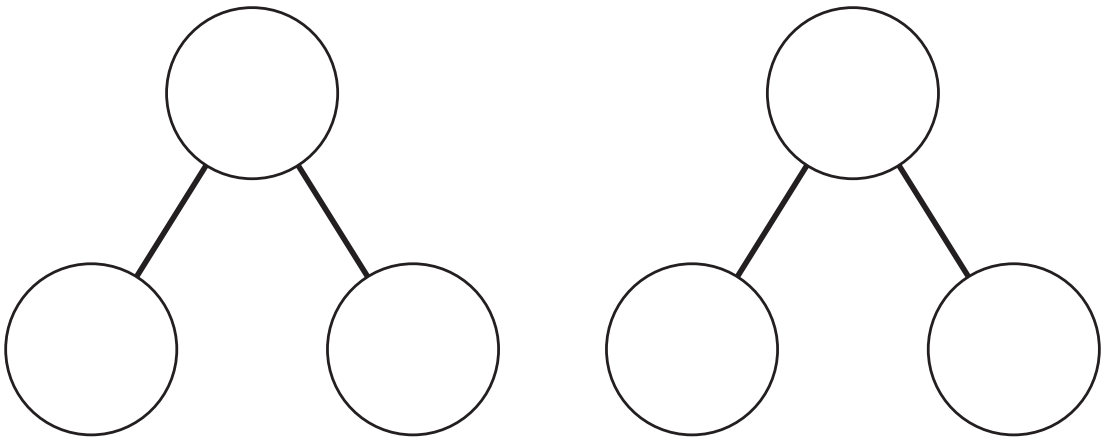

Complete the part-whole models to show two ways he could do this.

2 marks

6

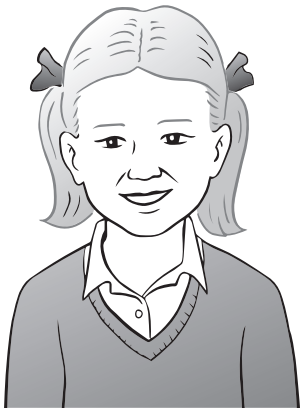

Brooke is talking about adding 100

Brooke

When you add 100 to a number it **only** changes the hundreds column.

For example 2,570 + 100 = 2,670

Give an example to show that Brooke is not correct.

1 mark

7 Complete the number track.

0	25	50				150

1 mark

8 Here is a correct calculation.

$$568 + 422 = 990$$

Tick the statements that are true.

$422 - 990 = 568$ ☐

$422 + 568 = 990$ ☐

$422 = 568 - 990$ ☐

$422 = 990 - 568$ ☐

1 mark

Complete the missing number to make this statement true.

$568 + \boxed{} = 1{,}010$

1 mark

9 Amir has £275

He gives £105 to his mum and £80 to his dad.

He shares the money that is left equally between his 10 friends.

How much money does each friend receive?

Show your method

£

2 marks

10

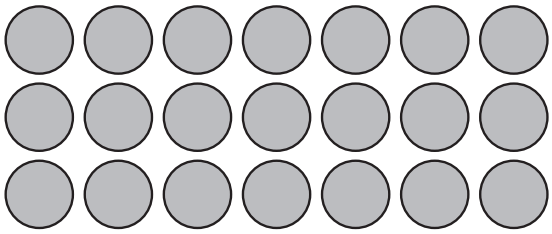

Complete a multiplication fact that each image represents.

☐ × ☐ = ☐

1 mark

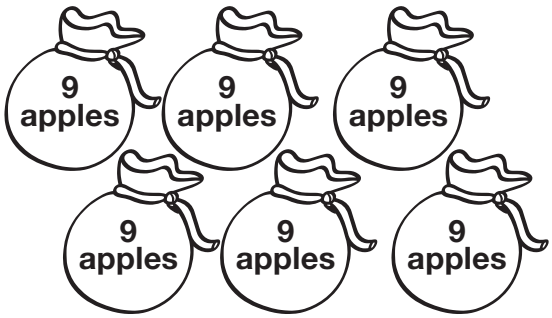

☐ × ☐ = ☐

1 mark

Complete the number sentences.

3	×		=	18
3	×		=	180
180	÷		=	30

3 marks

11

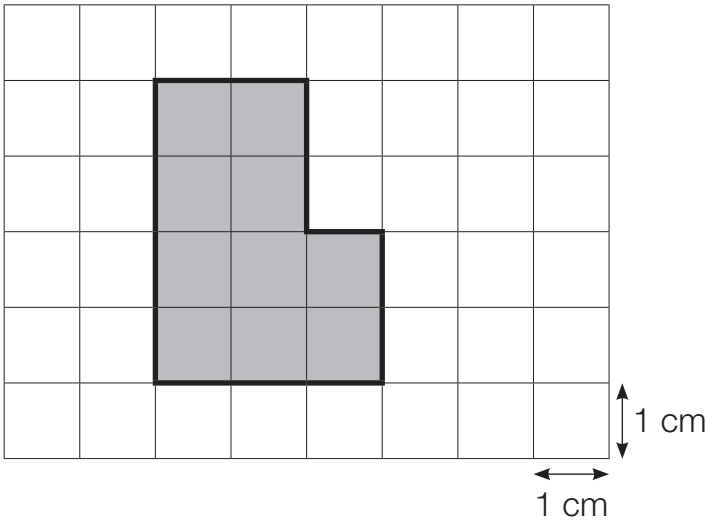

A shape is drawn on a centimetre squared grid.

Work out the perimeter of the shape.

cm

1 mark

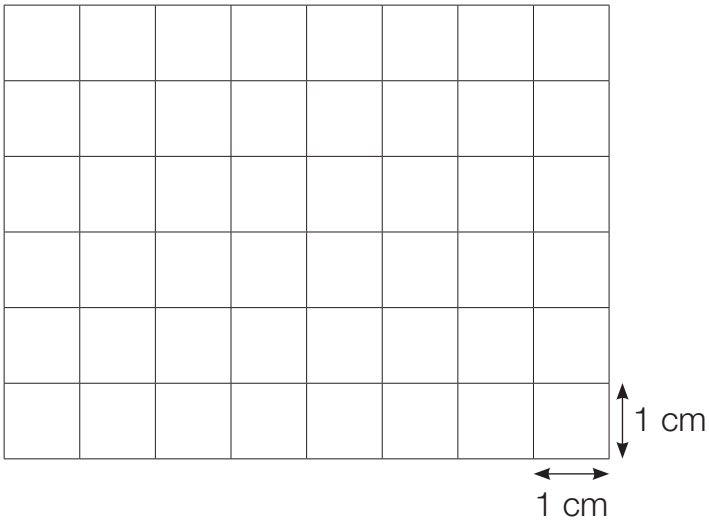

Draw a rectangle with a perimeter of 12 cm on this centimetre squared grid.

1 mark

12 Complete the missing numbers.

$$3 \div \square = \square \times 3$$

1 mark

13 Use **<**, **>** or **=** to make the statements correct.

3 thousands, 4 hundreds and 2 ones ○ 3,420

1,000 less than 9,700 ○ 1,000 more than 8,700

3,997 rounded to the nearest 10 ○ 4,000

3 marks

14

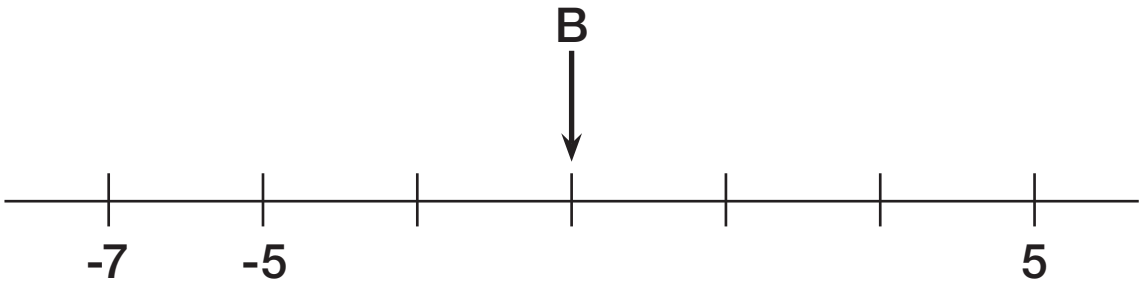

Here is a number line.

What number is B pointing to?

1 mark

15 Courtney is using the column method to work out 3,999 + 5,999

	3	9	9	9
+	5	9	9	9
	9	9	9	8
		1	1	1

Explain a more efficient way that Courtney could have worked out the addition.

1 mark

16

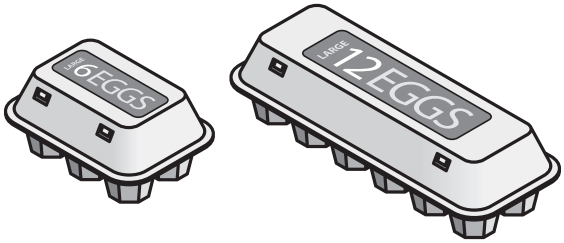

Eggs are packed in boxes of 6 and boxes of 12

The table shows the number of eggs sold in a shop on a Saturday.

Size of box	Sales
Box of 6	12
Box of 12	10

On Sunday, the shop sells 150 fewer eggs than they did on Saturday.

They do not sell any boxes of 12 eggs.

How many boxes of 6 eggs are sold on Sunday?

Show your method

boxes

3 marks

[BLANK PAGE]

Please do not write on this page.