Reception Maths Homework

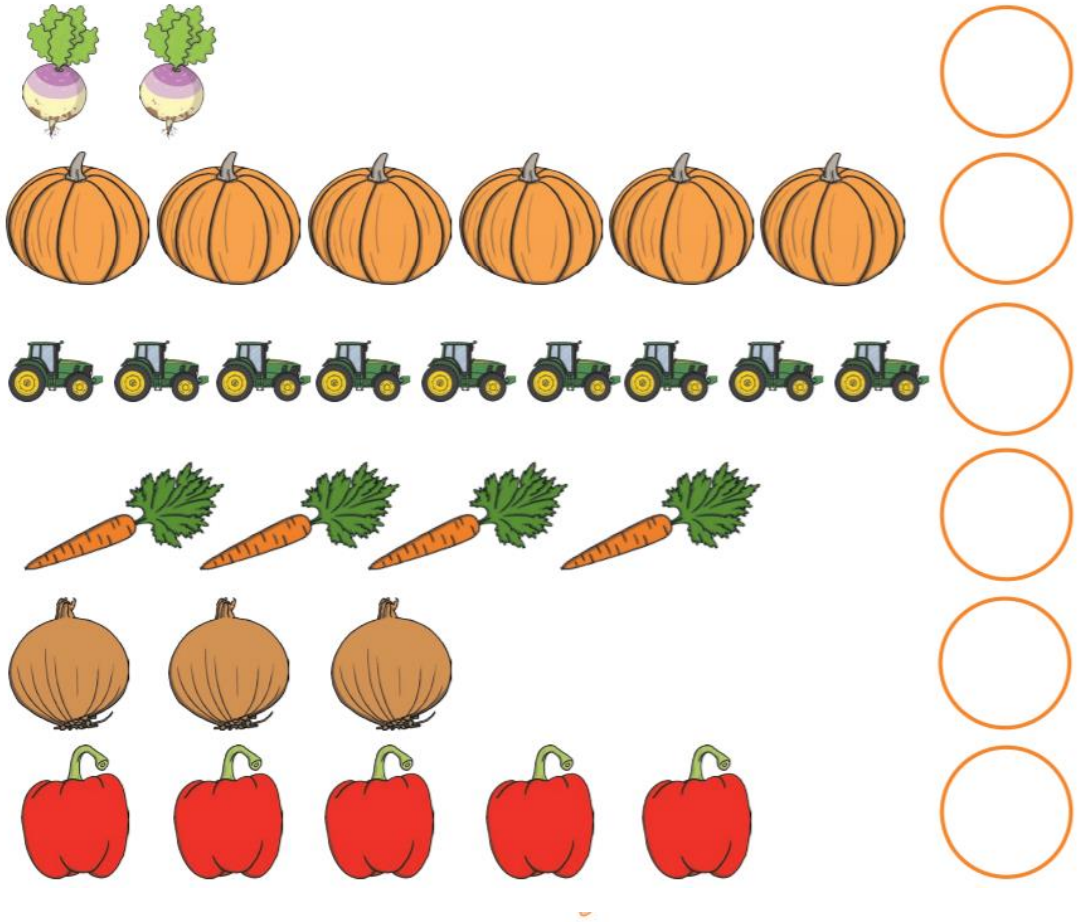

Write how many items there are in the circle

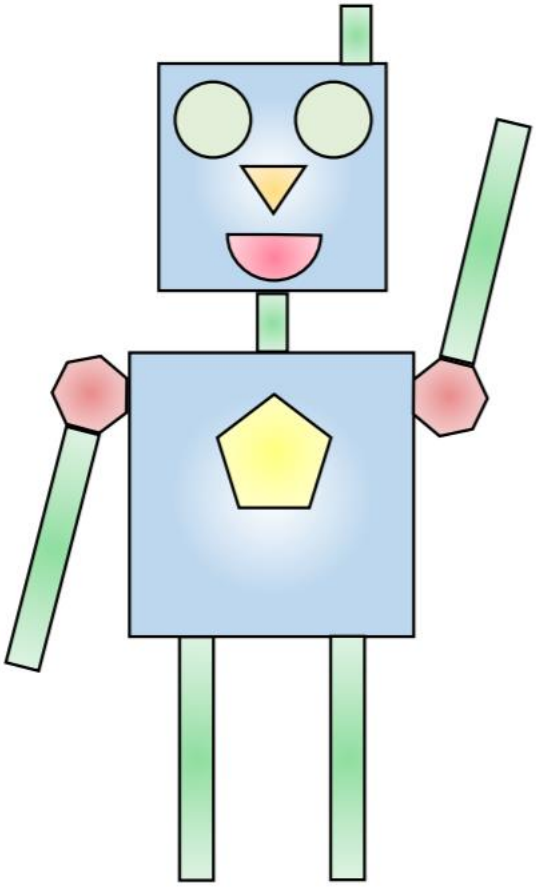

What shapes can you see on the robot?

Write them down in your homework book.

Now practice your number formations on the next page

Look Say Cover Write Numbers 0 - 10

Look and Say	Look, Say and Trace	Cover and Write
0	0	
1	1	
2	2	
3	3	
4	4	
5	5	
6	6	
7	7	
8	8	
9	9	
10	10	