W10 HOMEWORK

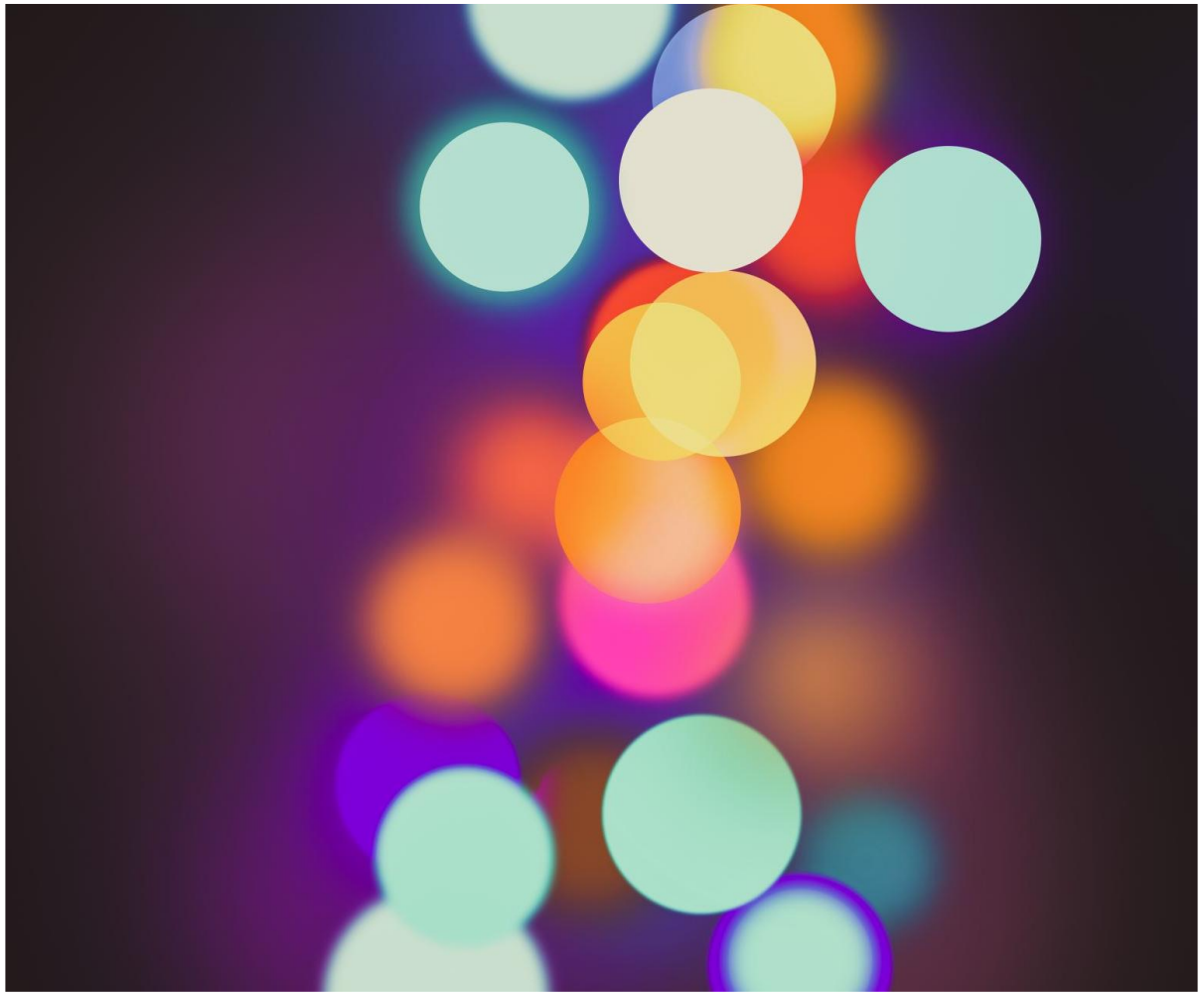

To all parents of Y3 and 4,

Please find the following homework to complete with your child. Please note: ALL homework must be completed in their RED Homework book and is due on every Tuesdays.

- Spelling
- Times table
- Math
- English

SPELLINGS TEST ON TUESDAY 17TH NOVEMBER 2020

1. Angrily
2. Crazily
3. Thoughtfulness
4. Weightless
5. Ugliness
6. Courageous
7. Curious
8. Suddenly
9. Humbly
10. Disappear

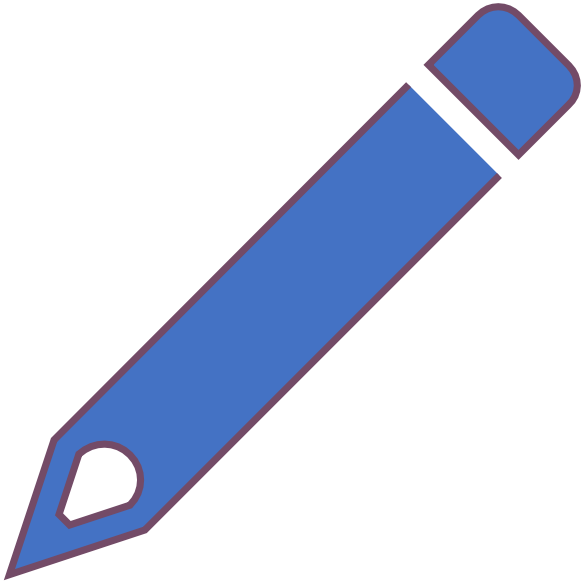

TIMESTABLE

- All students must LEARN their 6 times table and REVISE 1-5.

ENGLISH – COMPLETE IN YOUR HOMEWORK BOOKS.

1. Write a sentence for each word. The first one has been completed as an example.

a) unable	**b)** dishearten	**c)** misbehave	**d)** untrained
e) disown	**f)** disappear	**g)** unhappy	**h)** misinform
i) unzip	**j)** unwell	**k)** dislike	**l)** miscount
m) disinfect	**n)** uncover	**o)** undo	**p)** unlucky

a) *I was unable to go to the park because it was raining.*

CONTINUE – COMPLETE THESE QUESTIONS IN YOUR HOMEWORK BOOK.

1. CHANGE THE FOLLOWING ADJECTIVES INTO NOUNS USING THE SUFFIX –NESS.

Adjectives	Nouns
A) hard	
B) fair	
C) silly	
D) rude	
E) fit	

2. Can you write the correct noun in these sentences?

a) The girl gets sick in a car. She suffers with travel _____.

b) Jack always looked neat. He was well known for his _____.

3. Which of these words are spelt correctly?

a) gooddness ☐

goodness ☐

b) weakkness ☐

weakness ☐

c) sillyness ☐

silliness ☐

MATH HOMEWORK

(Y3) This week for math we looked at:

- Subtracting 3-digit numbers by 1-digit.
- Subtracting 2-digits by 2-digits

- (Y4) This week our learning aim was:
  - Subtract a 3-digit number from a 3-digit number
  - Subtract two 4-digit numbers

As part of their math homework I would like students to practice questions using column method.

Please find questions on the next page.

All QUESTIONS to be completed in their homework books and children MUST show their working out clearly.

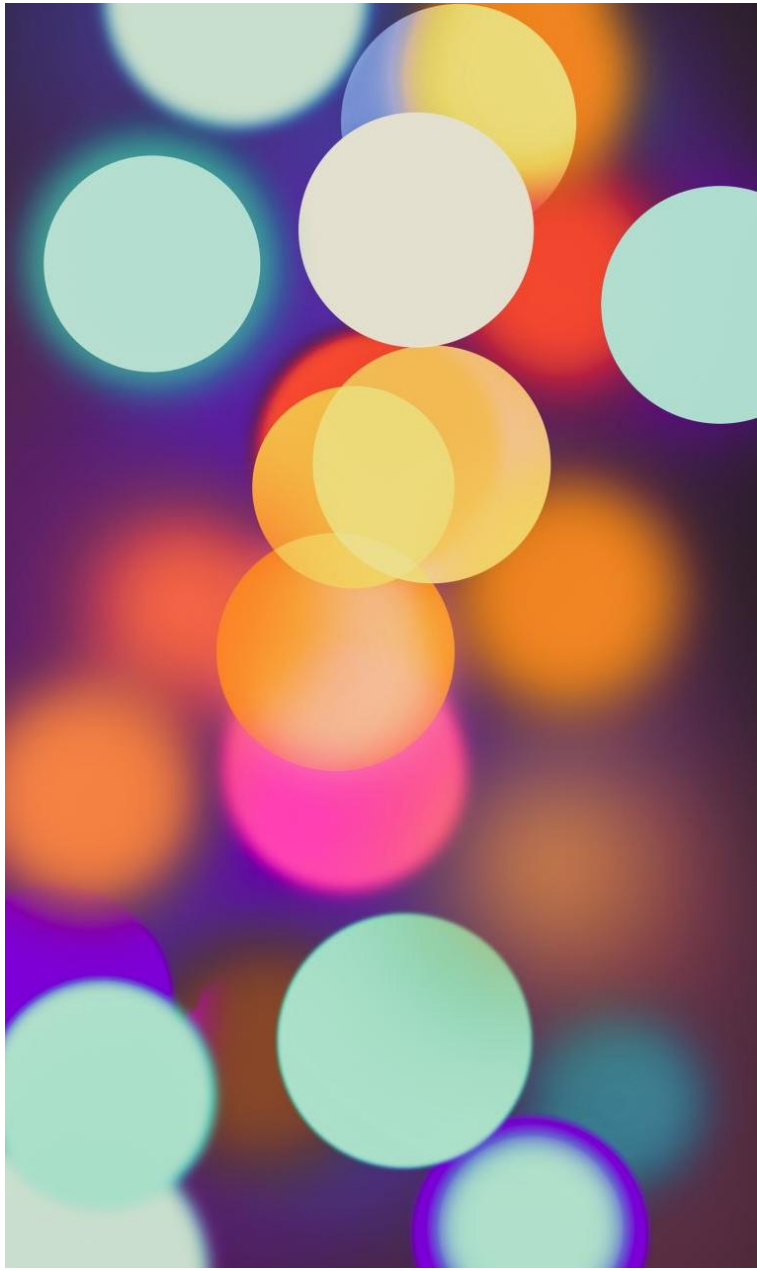

Y3

Subtracting Ones from a 3-Digit Number

LO: to subtract ones from a 3-digit number

Calculate the answer to the following:	Calculate the answer to the following:
1) 166 - 3 =	9) 145 - 8 =
2) 295 - 4 =	10) 213 - 7 =
3) 307 - 5 =	11) 383 - 5 =
4) 489 - 7 =	12) 491 - 4 =
5) 578 - 4 =	13) 571 - 5 =
6) 636 - 2 =	14) 678 - 9 =
7) 794 - 3 =	15) 722 - 6 =
8) 959 - 8 =	16) 982 - 4 =

Y3

Calculate the answer to the following:

17) 122 - 6 =

18) 279 - _ = 271

19) ___ - 7 = 329

20) 459 - 3 =

21) 566 - _ = 557

22) 659 - 4 =

23) 779 - 5 =

24) ___ - 8 = 944

Challenge

Explain how you would use 14 - 8 = 6 to calculate 384 - 8.

Y4

Subtract two 4-digit numbers – no exchange

Rose Maths

1

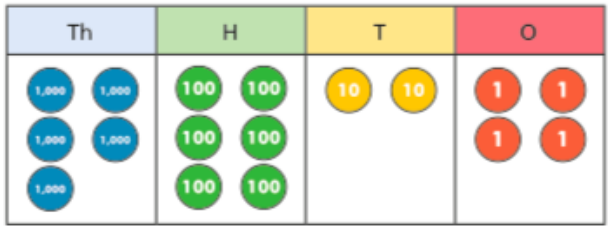

Use the place value chart to work out 5,624 – 2,301

5,624 – 2,301 = ☐

Complete the calculation.

		Th	H	T	O	
		5	6	2	4	
	–	2	3	0	1	

What is the same about the representations?
What is different?

2 Use the place value charts to complete the calculations.

a)

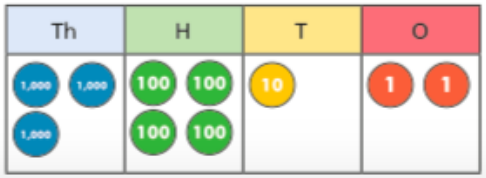

3,412 – 1,201

		Th	H	T	O	
		3	4	1	2	
	–	1	2	0	1	

b)

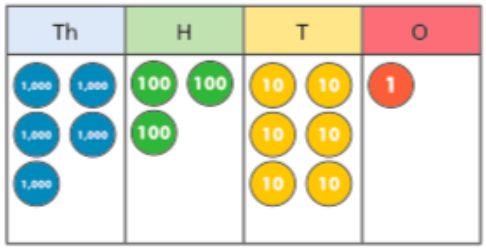

5,361 – 3,241

		Th	H	T	O	
		5	3	6	1	
	–	3	2	4	1	

c)

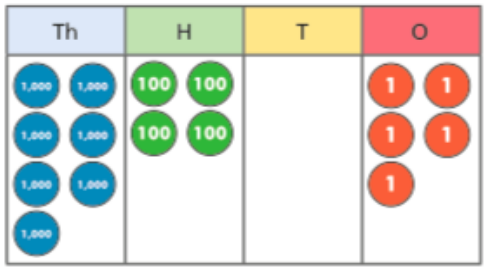

7,405 – 404

		Th	H	T	O	
		7	4	0	5	
	–		4	0	4	

3 Complete the calculations.

a)

		Th	H	T	O	
		9	3	1	6	
	–	7	2	0	5	

c)

		Th	H	T	O	
		4	9	2	7	
	–		3	1	5	

b)

		Th	H	T	O	
		8	0	6	1	
	–	3	0	6	0	

Y4

4 Aisha is calculating 7,585 – 316

		Th	H	T	O	
		7	5	8	5	
	–	3	1	6		
		4	4	2	5	

7,585 – 316 = 4,425

Do you agree with Aisha? _____

Explain your answer.

5 Complete the calculations. Show your workings.

a) 6,205 – 104 = ☐

b) 3,749 – 1,642 = ☐

c) ☐ = 5,371 – 3,260

d) ☐ = 9,853 – 853

6

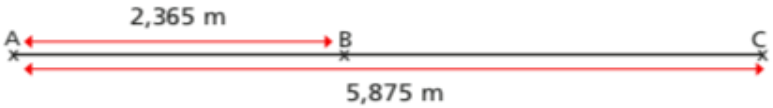

The distance from A to B is 2,365 m.

The distance from A to C is 5,875 m in the same direction.

How far is C from B?

☐

7 Whitney and Ron are playing a game.

Whitney has 1,353 points.

Ron has 230 points fewer than Whitney.

How many points do they have altogether?

☐